แบบฝึกหัด 1.5

1 นับและเขียนตัวเลขฮินดูอารบิกแสดงจำนวน

1) 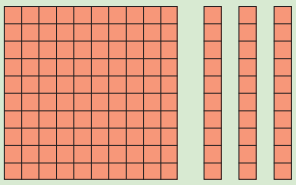

---

2) 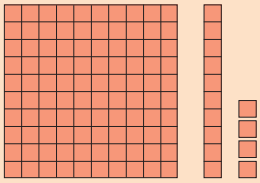

---

3) 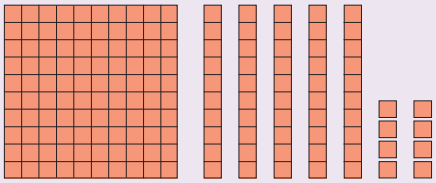

---

4) 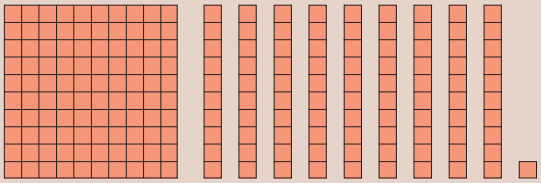

---

5) 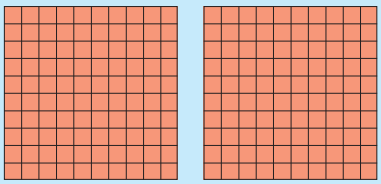

---

6) 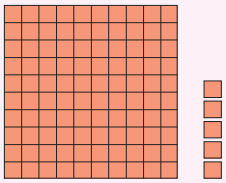

---

2 วงรอบภาพให้เท่ากับจำนวนที่กำหนด

1)

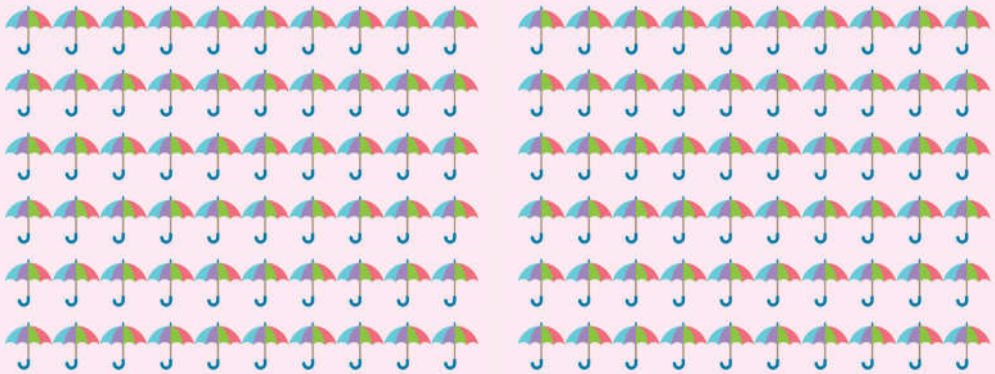

110

2)

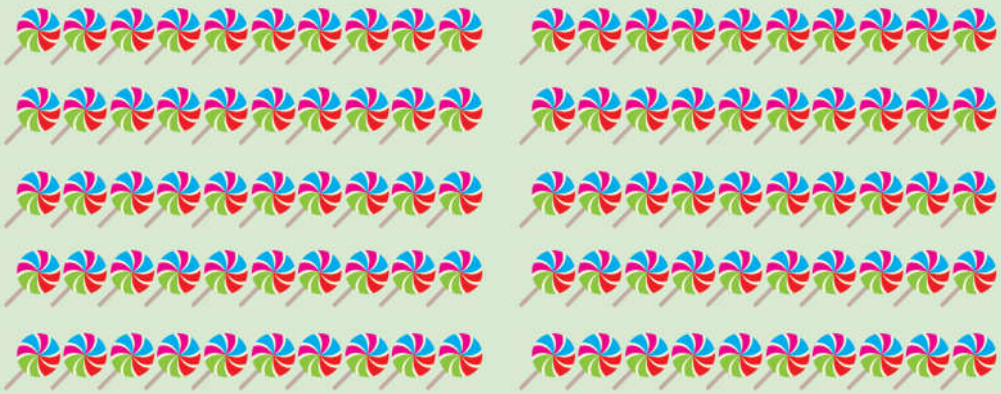

96

3)

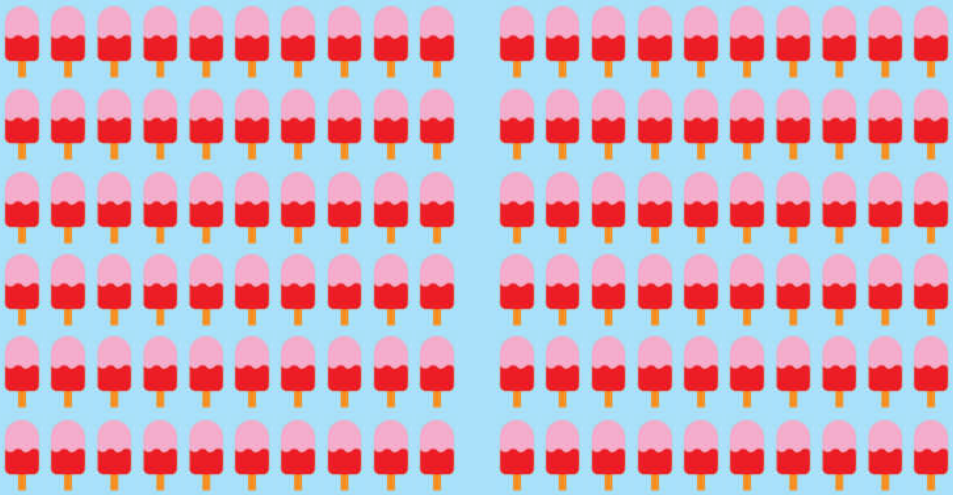

102

4)

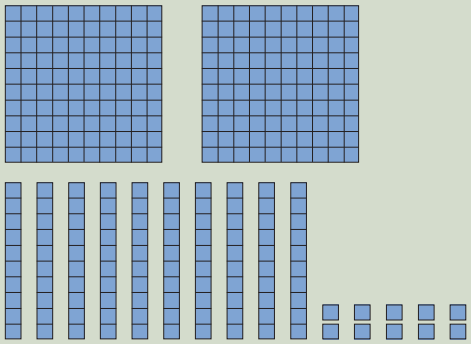

180

5)

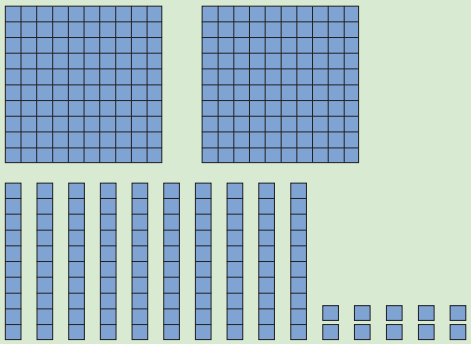

108

6)

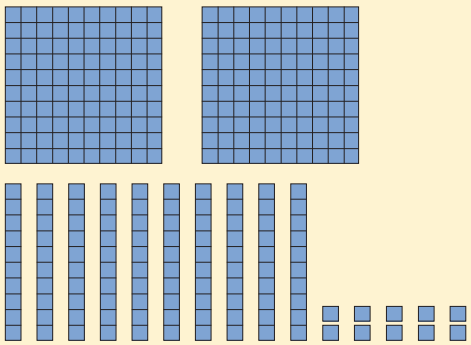

179

7)

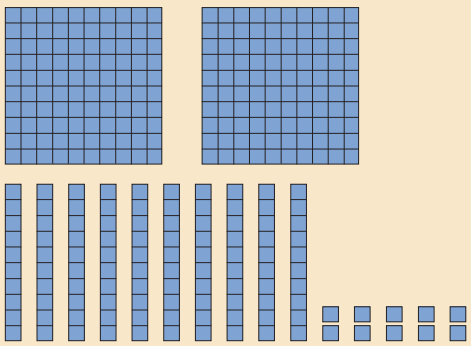

200