แบบฝึกหัด 1.1

1 เขียนตัวเลขฮินดูอารบิก ตัวเลขไทย และตัวหนังสือแสดงจำนวน

1) 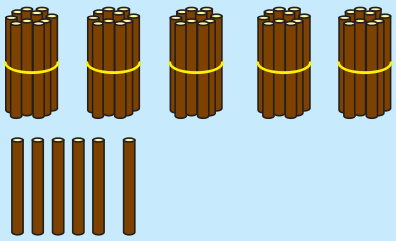

---

2) 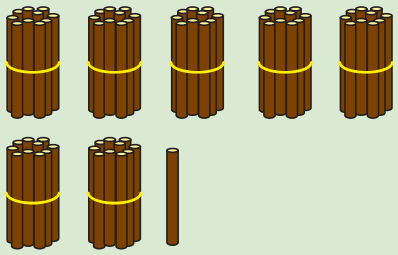

---

3) 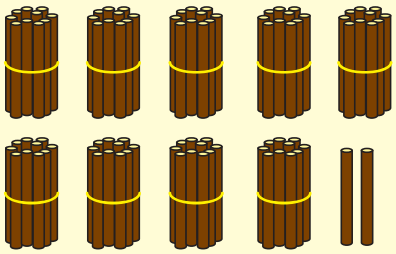

---

4) 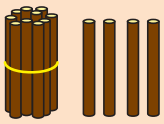

---

5) 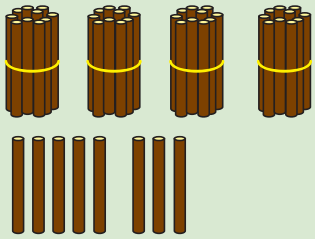

---

6) 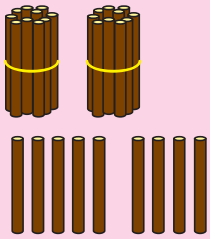

---

7) 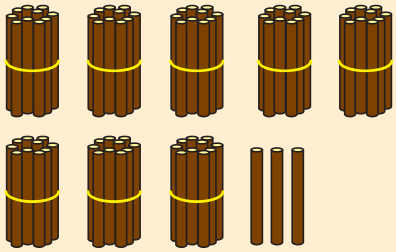

---

8) 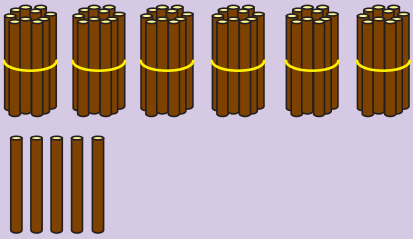

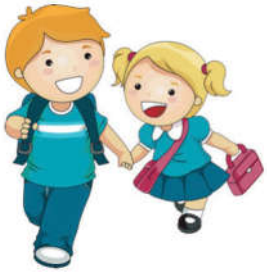

2 เขียนวงล้อมรอบไม้ให้เท่ากับจำนวนที่กำหนด

1) 23

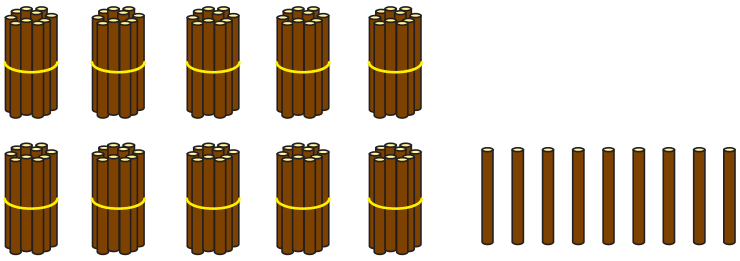

2) 78

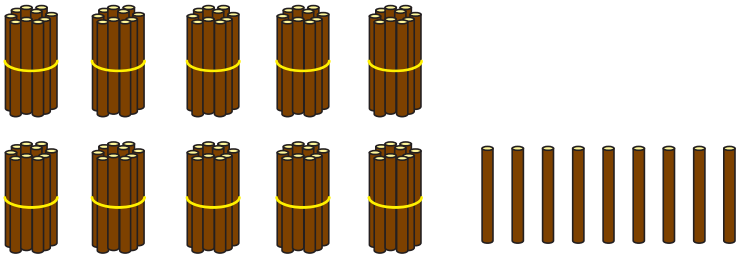

3) 32

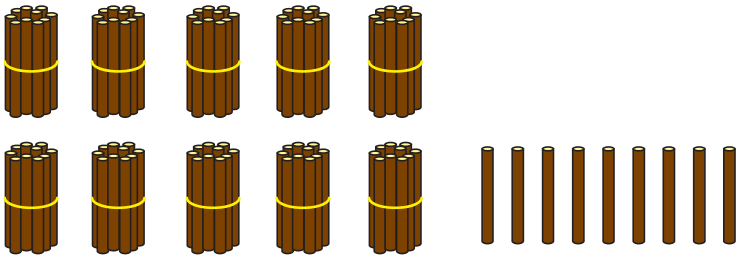

4) 41

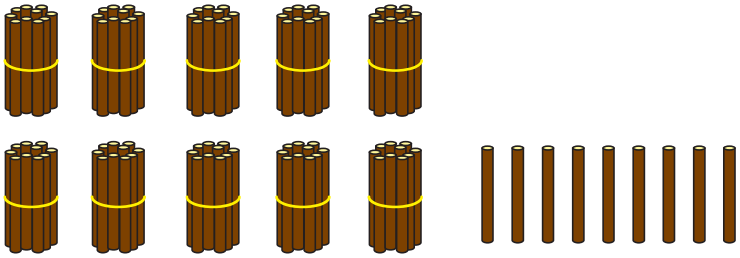

5) 98

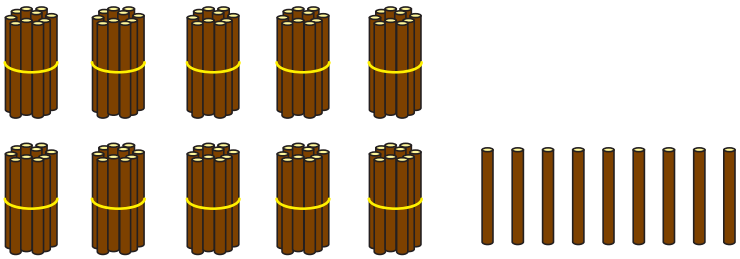

3 เขียนวงล้อมรอบไม้ให้เท่ากับจำนวนที่กำหนด

1) ๓๔

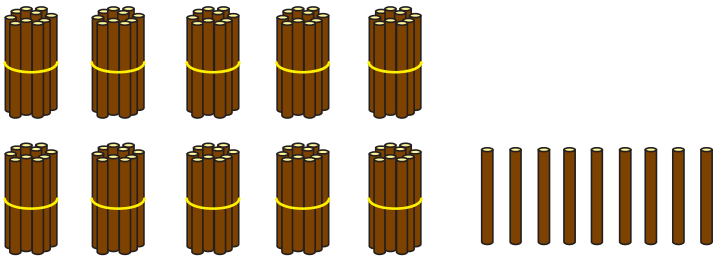

2) ๒๖

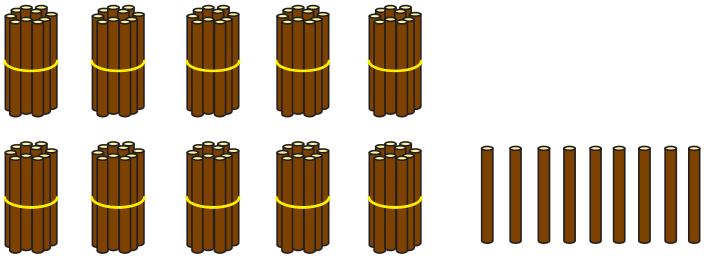

3) ๕๙

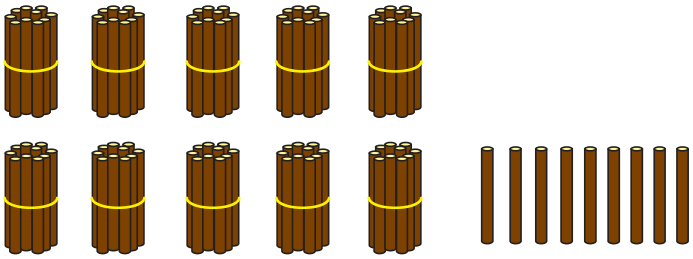

4) ๔๕

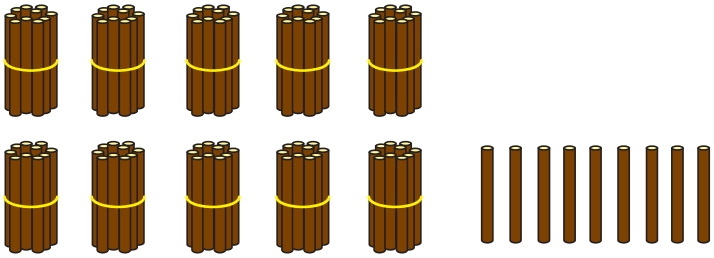

5) ๙๓

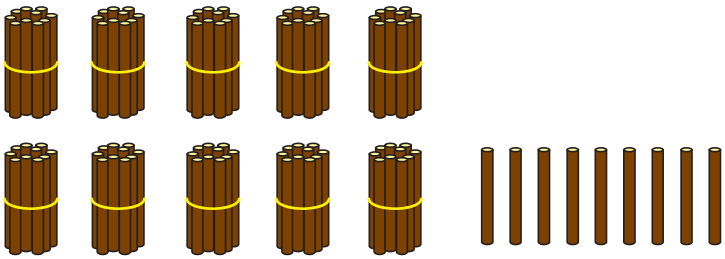

4 เขียน × ทับภาพ ตัวเลข หรือตัวหนังสือ ที่แสดงจำนวนที่เท่ากัน

1)

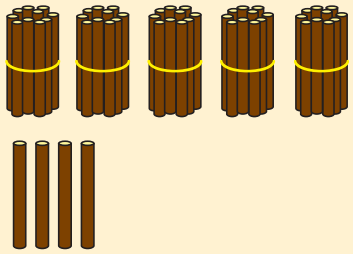

45

54

2)

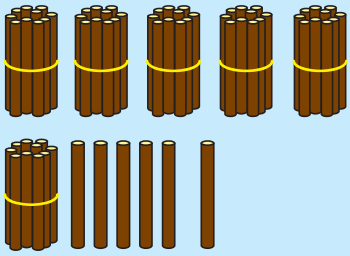

หกสิบ

66

3)

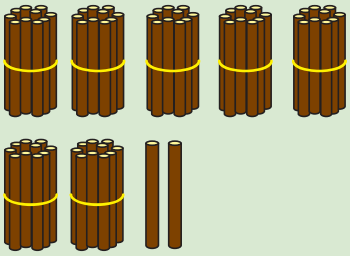

72

๘๒

4)

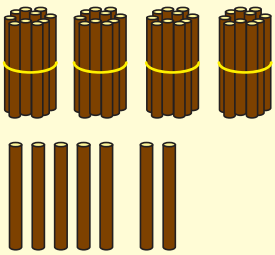

สี่สิบเจ็ด

37

5)

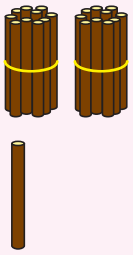

๒๑

ยี่สิบ