แบบฝึกหัด 2.26

1 เขียนประโยคสัญลักษณ์จากสถานการณ์ที่กำหนด

1) 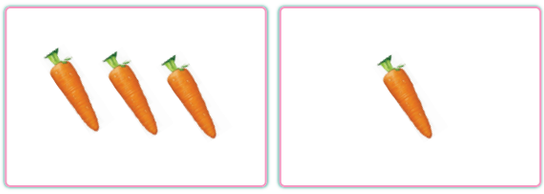 □ + □ = □

2) 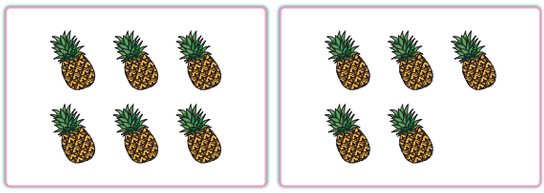 □ + □ = □

3) 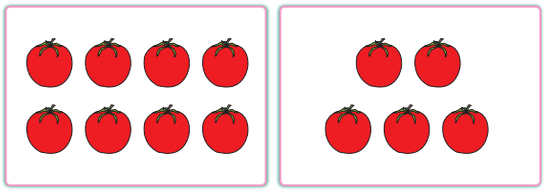 □ + □ = □

4) 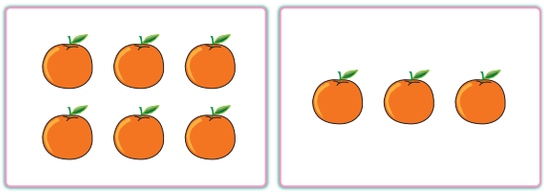 □ + □ = □

5) 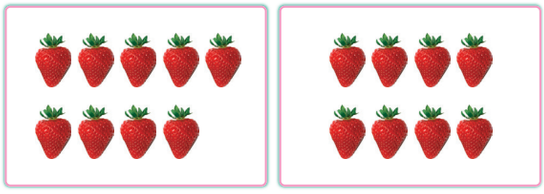 □ + □ = □

6102084L02□□□□□□□□□□□□□□□□□□□□□□□_□.1 □□□□□ 2.indd 196 6/30/18 9:59 AM

❷ เขียนประโยคสัญลักษณ์จากสถานการณ์ที่กำหนด

1) 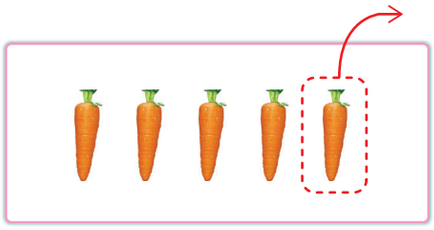

☐ - ☐ = ☐

2) 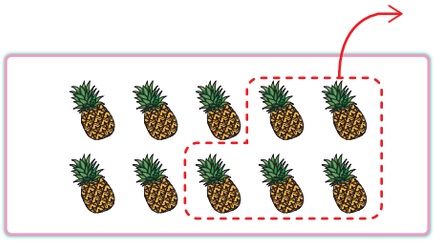

☐ - ☐ = ☐

3) 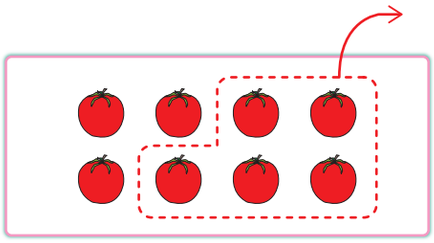

☐ - ☐ = ☐

4) 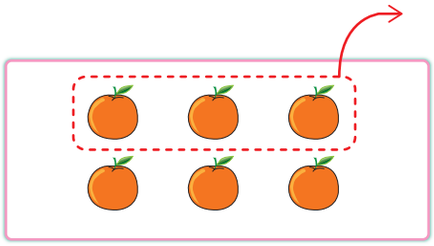

☐ - ☐ = ☐

5) 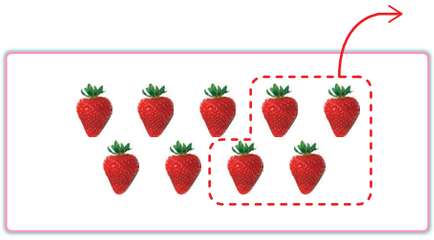

☐ - ☐ = ☐

6102084L02□□□□□□□□□□□□□□□□□□□□□□□_□.1 □□□□□ 2.indd 197 6/30/18 9:59 AM